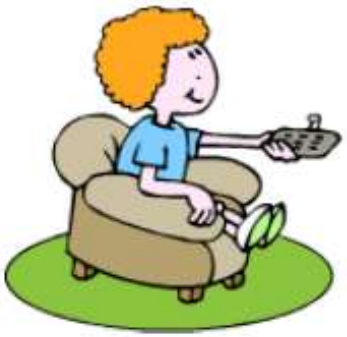

It is now 3:30 pm.

Aleesha's favourite television show starts in three-quarters of an hour.

What time does the show start?

- 3:45 pm
- 4:05 pm
- 4:15 pm
- 5:15 pm

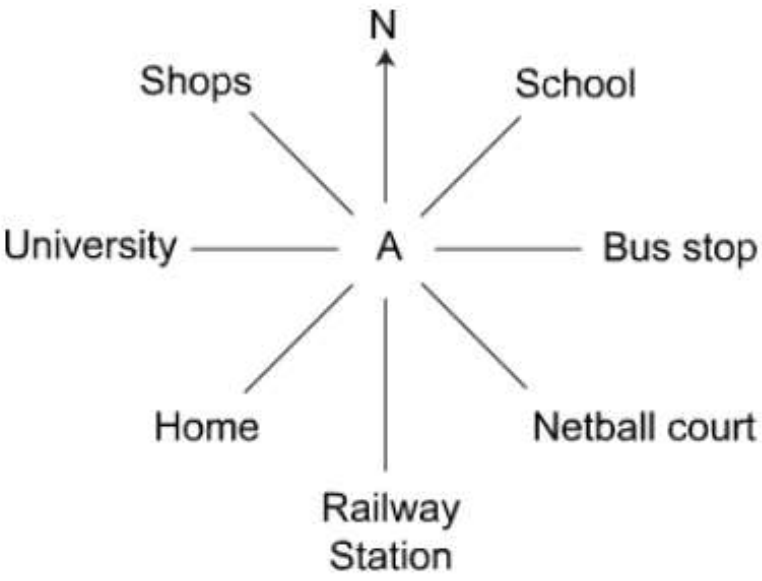

Amanda drew a compass rose.

She put herself at position **A**.

What is the direction of the netball court?

- South-West
- South-East
- North-West
- North

Omar drew these shapes.

Which one of the shapes does not have any lines of symmetry?

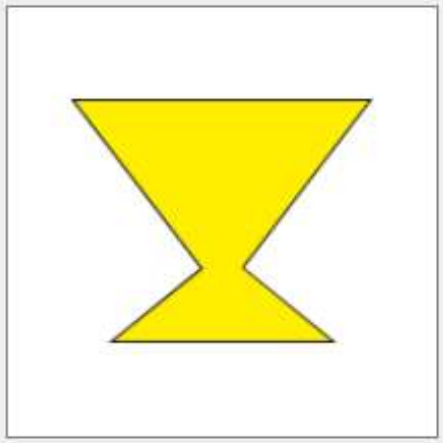

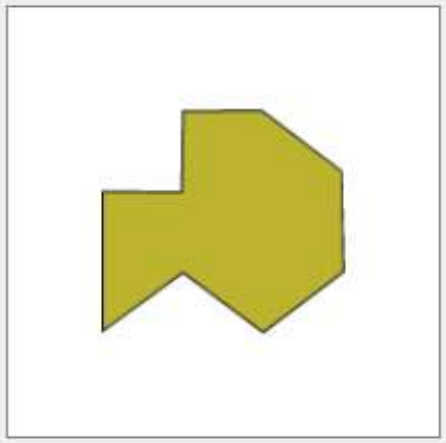

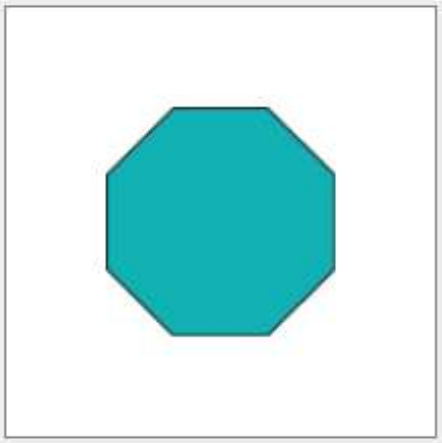

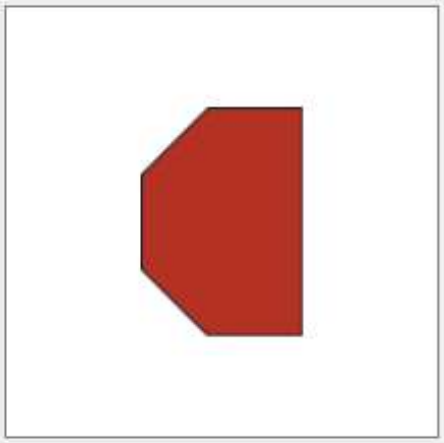

Which one of the following shows the net of a closed cylinder?

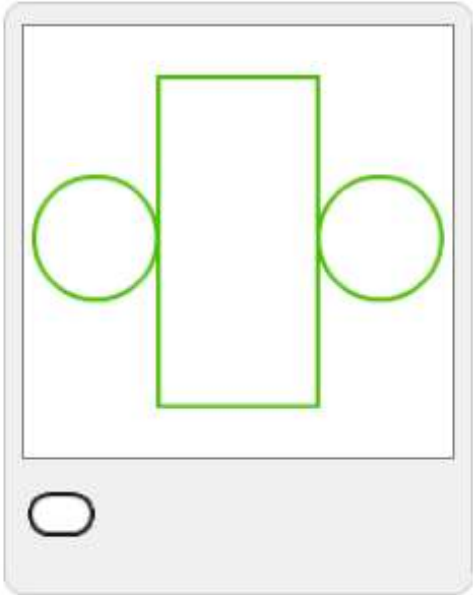

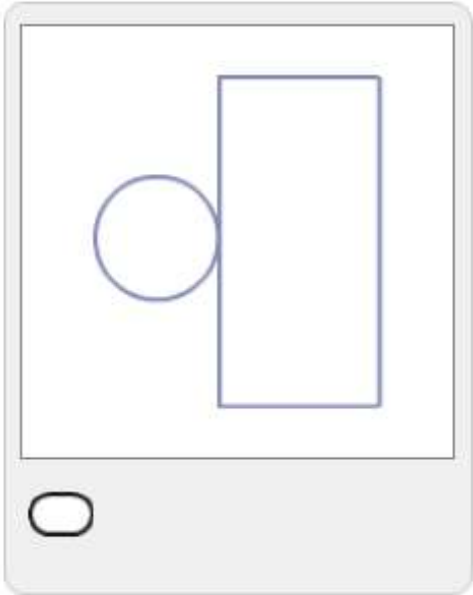

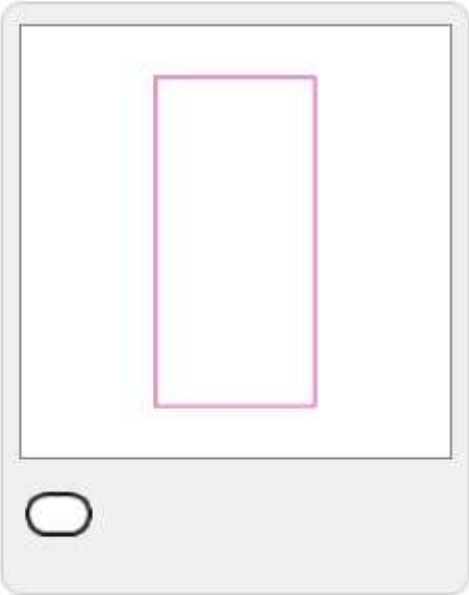

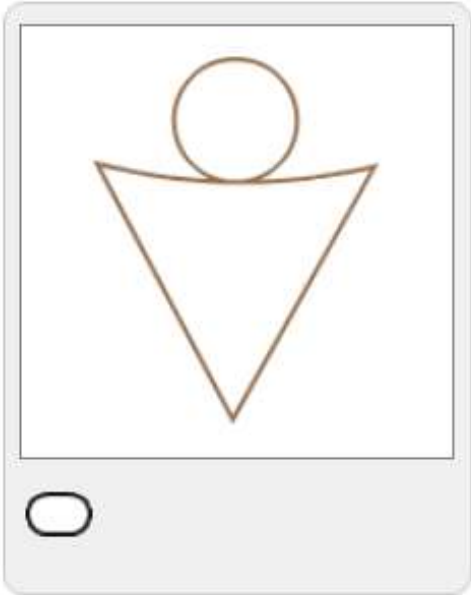

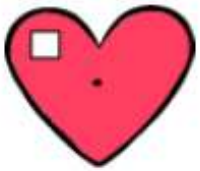

Clara drew a square inside a heart.

She rotated this shape through 180 degrees around its centre.

Which one of these shows the shape after the rotation?

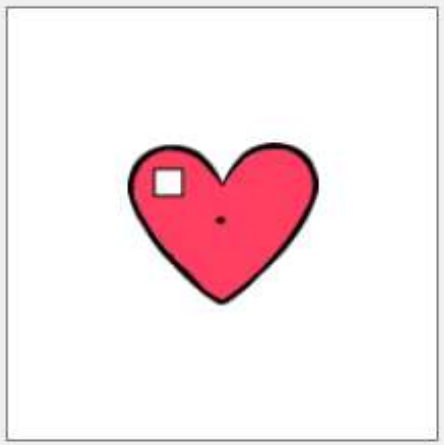

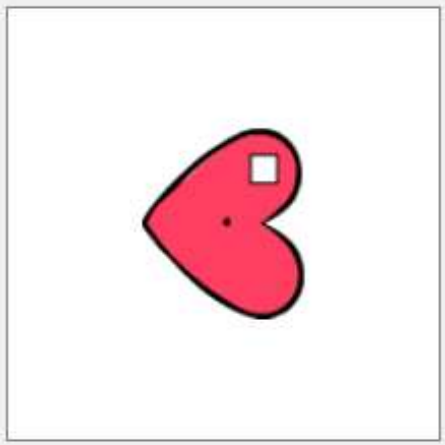

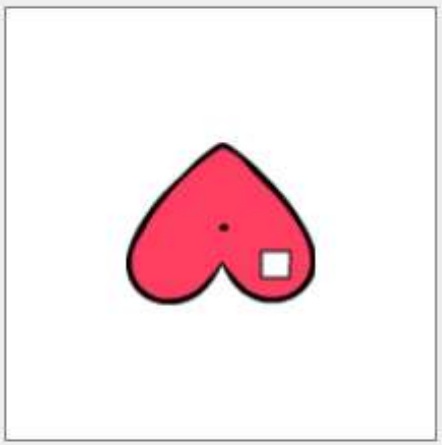

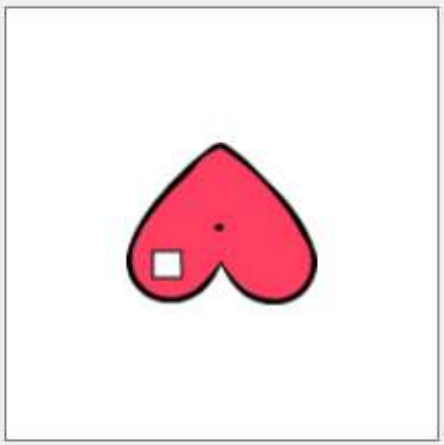

Sarah wrote down how she spent last Saturday.

Time	Activity
8:15 am	Wake up
10:00 am	Netball
12:00 noon	Lunch
1:00 pm	Movies
3:15 pm	Visiting friends
6:00 pm	Dinner
7:00 pm	Watch television
9:00 pm	Bed

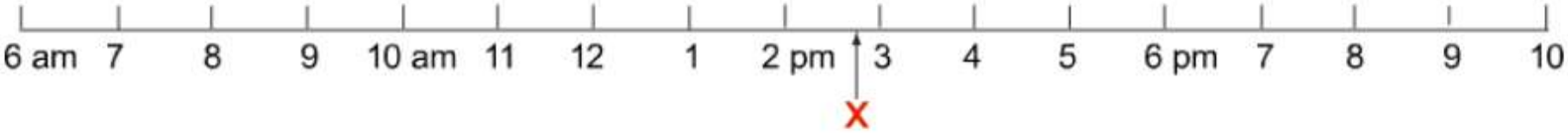

Sarah used a timeline to summarise her activities.

Timeline of Sarah's Saturday activities

What was Sarah doing at time X?

- movies
- lunch
- dinner
- visiting friends

The mass of fruit and vegetables are shown in the table.

Image Not found

George placed in order some of the items, from lightest to heaviest.

Which order is correct?

- zucchini, capsicum, cucumber, pumpkin
- zucchini, rockmelon, capsicum, pumpkin
- zucchini, tomato, cucumber, pumpkin
- zucchini, cucumber, capsicum, rockmelon

Which one of these angles measures 270 degrees?

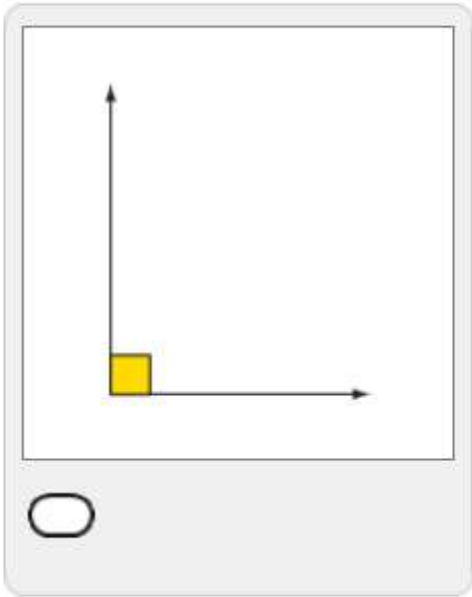

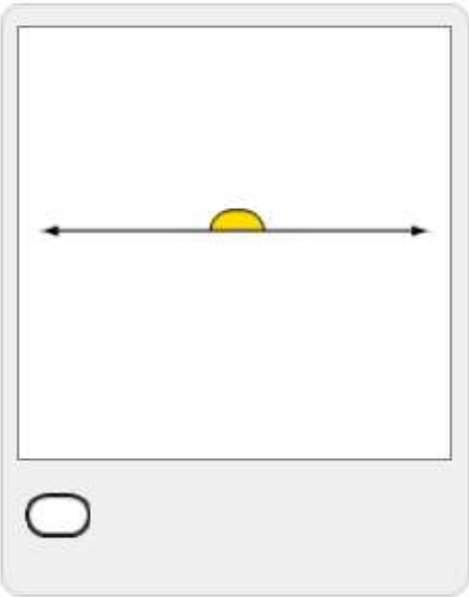

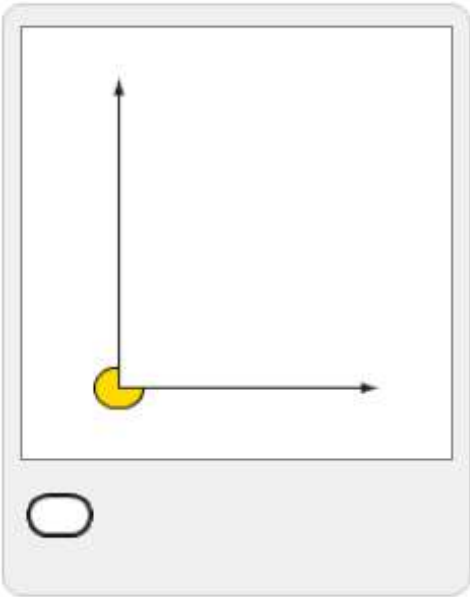

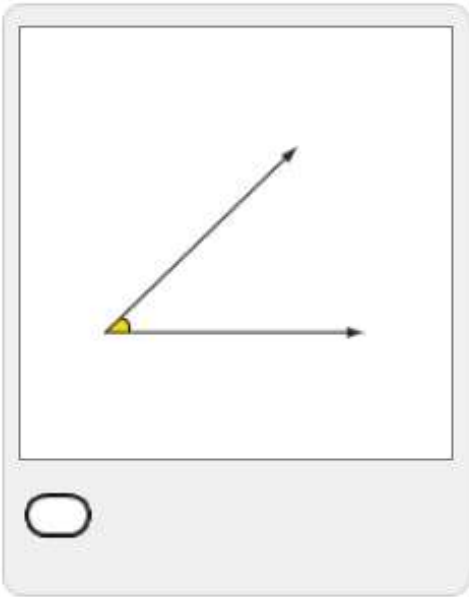

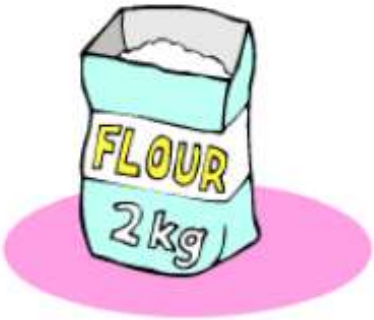

Heath opened a 2-kg bag of flour and used some of the flour to make a cake.

He has 1500 g left in the bag.

How much flour did Heath use?

- 500 g
- 750 g
- 1200 g
- 1300 g

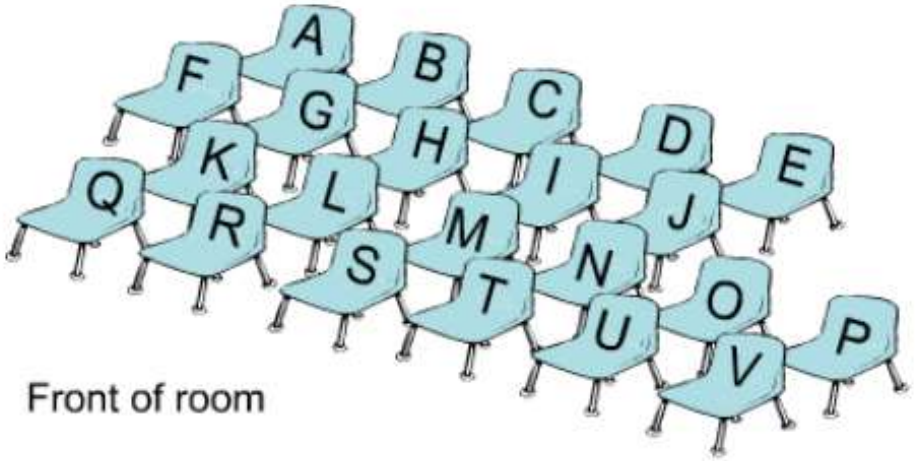

Here is a map of the seats in a classroom.

Erica sits at seat **I**.

When she is sitting at her seat, facing the front of the room, her friend Joanna sits on her left.

Which is Joanna's seat?

- H
- J
- D
- M

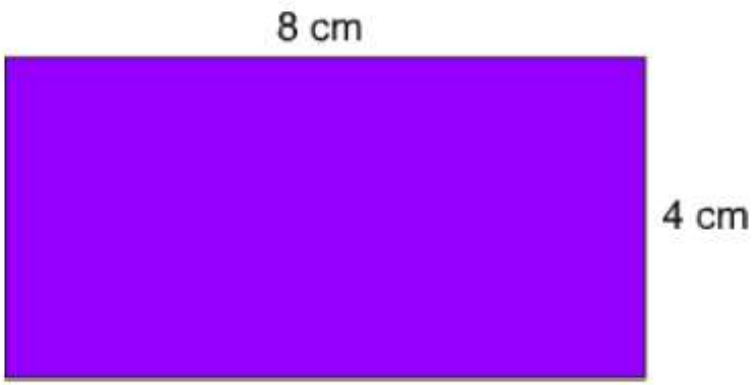

The sides of a rectangle have measurements of 8 cm and 4 cm.

What is the perimeter of the rectangle?

- 12 cm
- 16 cm
- 24 cm
- 32 cm

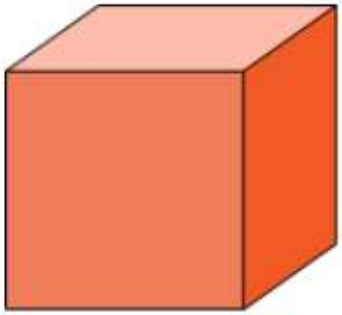

Leila looks at a cube.

She counts the number of edges, faces and vertices. Which statement is correct?

- The cube has 8 faces.
- The cube has 12 edges.
- The cube has 6 vertices.
- The cube has 8 edges.